M6 =27 days to go!

4

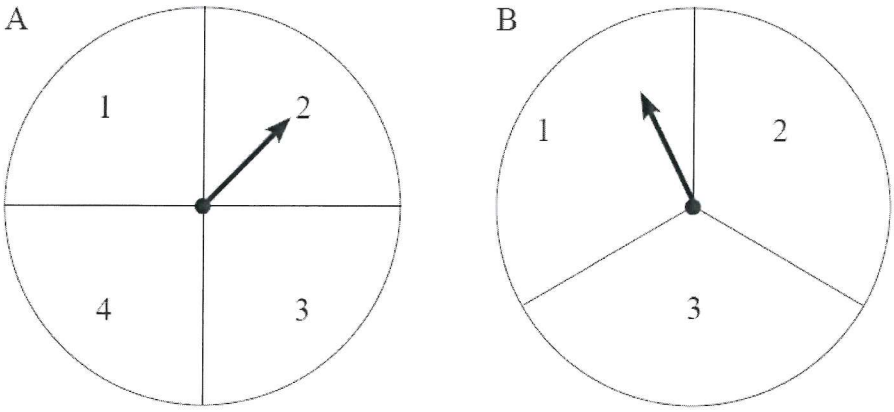

Spinners A and B are each spun once.

(a) Complete the table to show all the possible outcomes.

		Spinner B		
		1	**2**	**3**
Spinner A	**1**	1, 1	1, 2	1, 3
	2	2, 1	2, 2	2, 3
	3	3, 1	3, 2	3, 3
	4	4, 1	4, 2	4, 3

[1]

(b) What is the probability of getting the same number on each spinner?

1,1 circled

Answer $\frac{3}{12}$ [1]

(c) What is the probability of getting a bigger number on A than B?

eg 2, 1

triangles

Answer $\frac{6}{12}$ [1]

10 Sue bought 100 ml of suncream for £5.40 in Belfast.

While in Spain she bought 150 ml of suncream for 8.80 euro.

The exchange rate was £1 = 1.07 euro.

Was it better value in Belfast or in Spain?

Show your working.

Belfast
100ml
£5.40

Spain
150ml
€8.80

100ml
€5.86

Change £5.40 into € 5.778 $\xrightarrow{\times 1.07}$ = € 5.78

Answer _____ [5]

Belfast is better value by 8 pence or 9 pence.